Name _____ Date _____ Class _____

LESSON 12-3

# Multiplication and Division Equations

## *Practice and Problem Solving: D*

**Solve each equation. Graph the solution on the number line.**
**Check your work. The first is done for you.**

1.

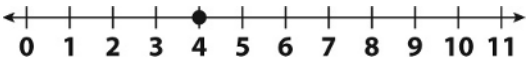

$8 = 2m$ $\quad m =$ **4**

   $\frac{8}{2} = \frac{2m}{2}$

   $4 = m$ $\quad 8 = 2 \bullet 4$✓

2.

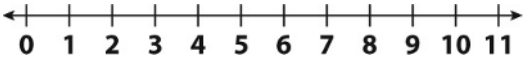

$\frac{a}{4} = 2$ $\quad a =$ ____

_____

_____

3.

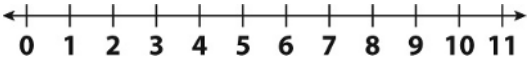

$12 = 3s$ $\quad s =$ ____

_____

_____

4.

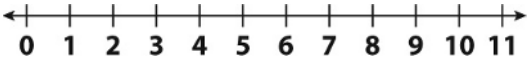

$\frac{u}{2} = 5$ $\quad u =$ ____

_____

_____

**Use the situation below to complete Exercises 5–8.**
**The first one is done for you.**

Jim knows the length of his garden is 12 feet. He knows the area of the garden is 60 $ft^2$. What is the width of Jim's garden?

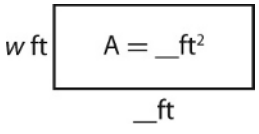


5. Fill in the known values in the picture at the right.
6. Write an equation you can use to solve the problem.

   _____

7. Solve the equation. $w =$ ____
8. Write the solution to the problem.

   _____

Original content Copyright © by Houghton Mifflin Harcourt. Additions and changes to the original content are the responsibility of the instructor.