Name _____ Date _____ Class _____

LESSON 9-3

Area of Circles

Practice and Problem Solving: D

Find the area of each circle to the nearest tenth. Use 3.14 for π. The first problem is done for you.

1. 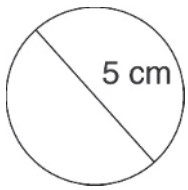

19.6 cm^2

2. 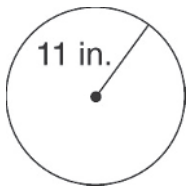

_____

3. 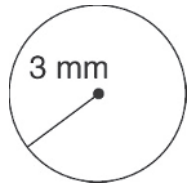

_____

4. 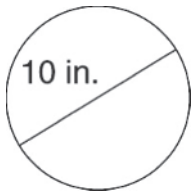

_____

5. 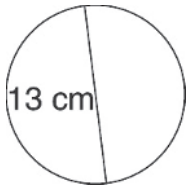

_____

6. 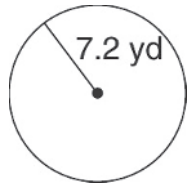

_____

Find the area of each circle in terms of π. The first problem is done for you.

7. 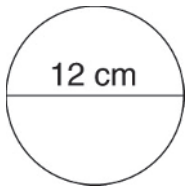

36π cm^2

8. 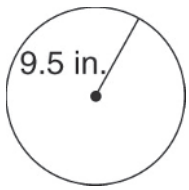

_____

9. 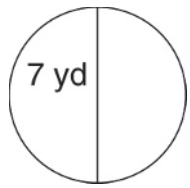

_____

10. 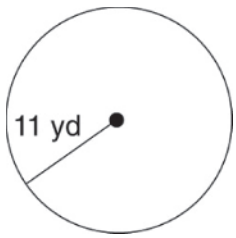

_____

11. 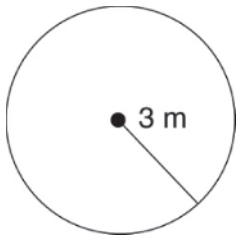

_____

12. 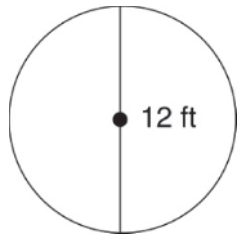

_____

Original content Copyright © by Houghton Mifflin Harcourt. Additions and changes to the original content are the responsibility of the instructor.